*Recommended to continue Base Ten Bank following instructions as written in Supplement A5 Activity 4 for May/June using a variety of strategies.

How many days have we been in school?

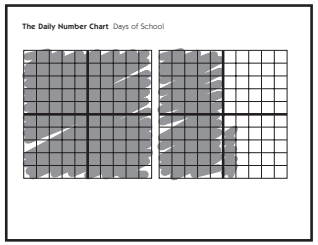

101	102	103	104	105	106	107	108	109	110
111	112	113	114	115	116	117	118	119	120
121	122	123	124	125	126	127	128	129	130
131	132	133	134	135	136	137	138	139	140
141	142	143	144	145	146	147	148	149	150
151	152	153	154						
				185					

Hundreds Grid

Daily Number Chart

154

100 + 54 = 154
25 + 25 + 25 + 25 + 50 + 4 = 154
(6 x 25) + 4 = 154
75 + 79 = 154
200 − 46 = 154
100 + (5 x 10) + 4 = 154
(200 − 50) + 4 = 154

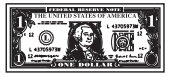

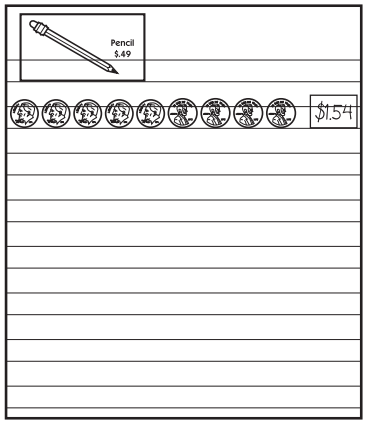

Coin Collector

How many days have passed this month?

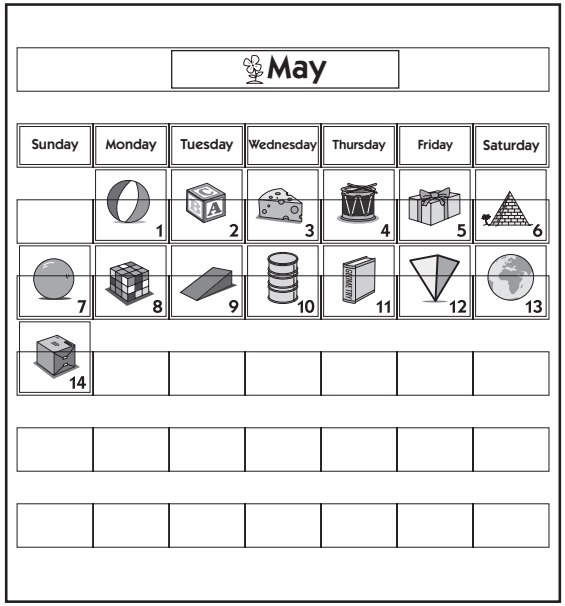

Calendar Grid

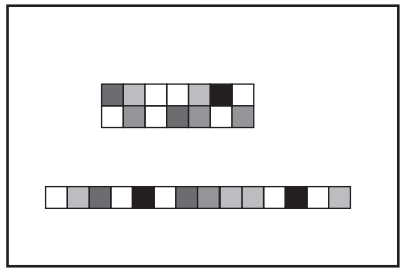

14

2 x 7 = 14
1 x 14 = 14

14 is a composite number.

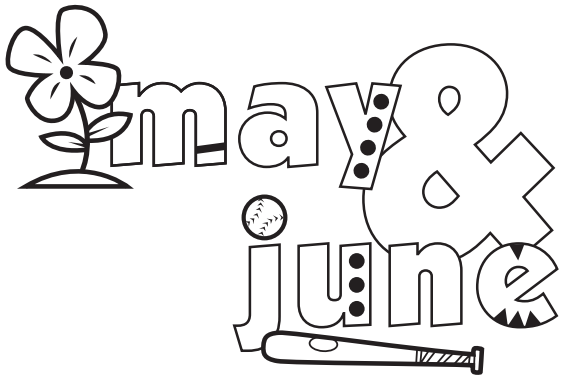

Magnetic Tile

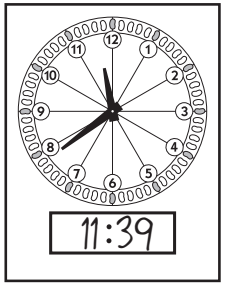

Bean Clock

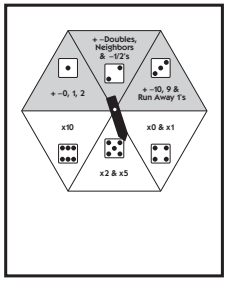

Here's today's workout

Workout Wheel 2